CLASS 12 BOARDS 2019

VIDEO SOLUTIONS

doubtnut पढ़ना हुआ आसान

FIRST APP TO PUBLISH VIDEO SOLUTIONS OF CLAS 12 BOARDS MATHS PAPER - AGAIN!!

Download Doubtnut Today

Ques No.	Question
01 - 8417347	If A is a square matrix of order 2 and $\|A\| = 4$, then find the value of $\|2AA'\|$, where A' is the transpose of matrix A. Watch Free Video Solution on Doubtnut
02A - 8417615	Find the angle between the line $\vec{r} = \left(2\hat{i} - \hat{j} + 3\hat{k}\right) + \lambda\left(3\hat{i} - \hat{j} + 2\hat{k}\right)$ and the plane $\vec{r}.\left(\hat{i} + \hat{j} + \hat{k}\right) = 3$ Watch Free Video Solution on Doubtnut
02B - 8417742	Find the co-ordinates of the point, where the line $\left(\frac{x+2}{1}\right) = \left(\frac{y-5}{3}\right) = \left(\frac{x+1}{5}\right)$ cuts the yz-plane. Watch Free Video Solution on Doubtnut
03 - 8417825	

	Find the differential equation representing the family of curves$y = -A\cos 3x + B\sin 3x.$ Watch Free Video Solution on Doubtnut
04 - 8417917	Find the differential of the function $\cos^{-1}(\sin 2x)w.\ r.\ tx.$ Watch Free Video Solution on Doubtnut
05 - 8417330	If an operation * on the set of integers Z is defined by $a \cdot b = 2a^2 + b$ then find (i) whether is is binary or not , and (ii) if binary , then is it commutative or not Watch Free Video Solution on Doubtnut
06A - 8417380	Four cards are drawn one by one with replacement from a well-shuffled deck of playing cards. Find the probability that at least three cards are of diamonds. Watch Free Video Solution on Doubtnut
doubtnut पढ़ना हुआ आसान	

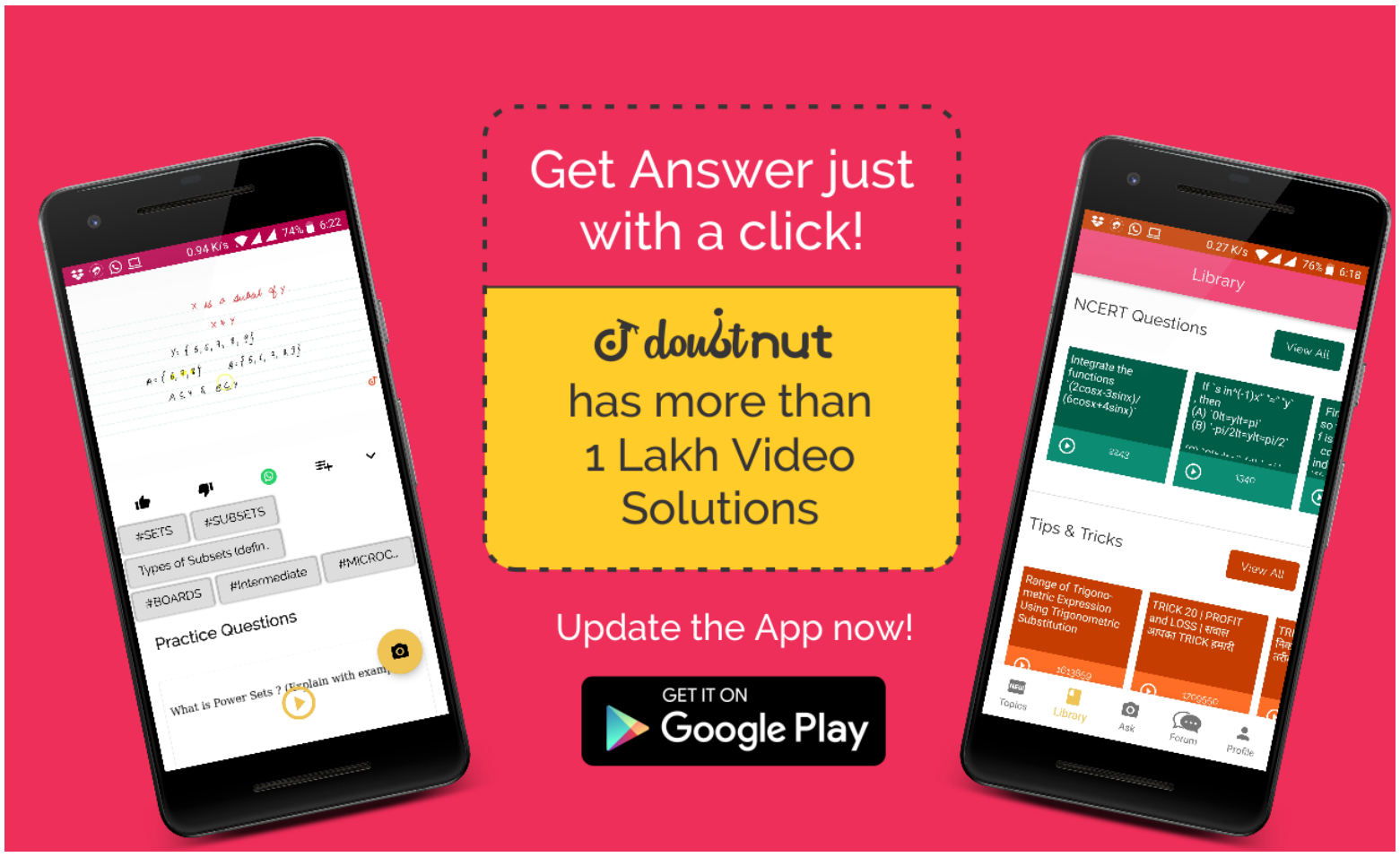

06B - 8417456

The probability of two students A and B coming to school are $\frac{2}{7}$ and $\frac{4}{7}$ respectively. Assuming that the events 'A coming on time' and 'B coming on time' are independent, find the probability only one of them comes on time.

Watch Free Video Solution on Doubtnut

07 - 8417528

Find the value of (x-y) from the matrix equation

$$2\begin{bmatrix} x & 5 \\ 7 & y-3 \end{bmatrix} + \begin{bmatrix} -3 & -4 \\ 1 & 2 \end{bmatrix} = \begin{bmatrix} 7 & 6 \\ 15 & 14 \end{bmatrix}$$

Watch Free Video Solution on Doubtnut

08 - 8417551

Solve the following differential equation: $\left(y+3x^2\right)\frac{dx}{dy} = x$

	Watch Free Video Solution on Doubtnut
09A - 8417628	Using vectors, prove that the points (2,-1,3) ,(3,-5,1) and (-1,11,9) are collinear Watch Free Video Solution on Doubtnut
09B - 8417708	For any two vectors $\vec{a}$ and $\vec{b}$, prove that $\left(\vec{a} \times \vec{b}\right)^2 = \left\|\vec{a}\right\|^2 \left\|\vec{b}\right\|^2 - \left(\vec{a} . \vec{b}\right)^2$ Watch Free Video Solution on Doubtnut
10A - 8417783	Find $\int \left(\frac{x-1}{(x-2)(x-3)} \right) dx$ Watch Free Video Solution on Doubtnut
10B - 8417823	Evaluate: $\int \frac{e^x}{\sqrt{5-4e^x-e^{2x}}} dx$ Watch Free Video Solution on Doubtnut
11 - 8417933	Find $\int e^x \left(\frac{2+\sin 2x}{2\cos^2 x} \right) dx$ Watch Free Video Solution on Doubtnut

doubtnut
पढ़ना हुआ आसान

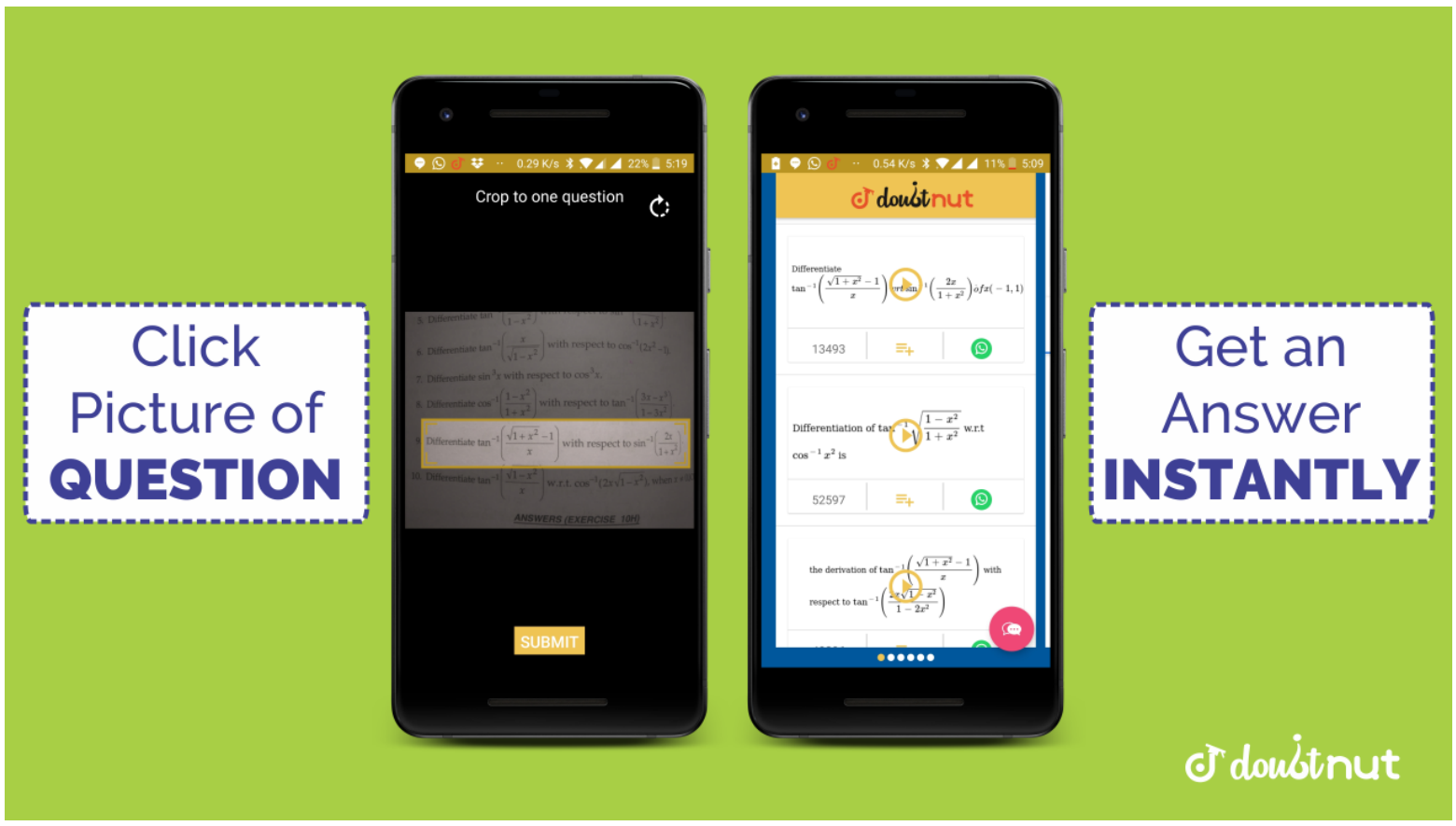

12 - 8418004

If A and B are independent events with $P(A) = \frac{3}{7}$ and $P(B) = \frac{2}{5}$ then find $P(A' \cap B')$

Watch Free Video Solution on Doubtnut

13 - 8417333

Find the equation of the plane passing through the point $(-1,\ 3,\ 2)$ and perpendicular to each of the planes $x + 2y + 3z = 5\ and\ 3x + 3y + z = 0.$

Watch Free Video Solution on Doubtnut

14 - 8417400

$$\int_1^5 (|x-1| + |x-2| + |x-4|)\, dx$$

Watch Free Video Solution on Doubtnut

15 - 8417512

	If x, y, z are different and $\Delta = \begin{vmatrix} x & x^2 & x^3 - 1 \\ y & y^2 & y^3 - 1 \\ z & z^2 & z^3 - 1 \end{vmatrix} = 0,$ then using properties of determinants, show that $xyz = 1$ Watch Free Video Solution on Doubtnut
16 - 8417601	Prove that $\sin^{-1}\left(\frac{4}{5}\right) + \tan^{-1}\left(\frac{5}{12}\right) + \cos^{-1}\left(\frac{63}{65}\right) = \frac{\pi}{2}$ Watch Free Video Solution on Doubtnut
17 - 8417674	Using vectors, find the value of x such that the four points A(x,5,-1), B(3,2,1), C(4,5,5) and D(4,2,-2) are coplanar. Watch Free Video Solution on Doubtnut
18A - 8417786	Differentiate $\tan^{-1}\left(\frac{3x - x^3}{1 - 3x^2}\right), \lvert x \rvert < \frac{1}{\sqrt{3}}$ w.r.t $\tan^{-1}\left(\frac{x}{\sqrt{1 - x^2}}\right)$ Watch Free Video Solution on Doubtnut
18B - 8417844	If

$$\sqrt{1-x^2}+\sqrt{1-y^2}=a(x-y), show \frac{dy}{dx}$$

$$=\sqrt{\frac{1-y^2}{1-x^2}}$$

Watch Free Video Solution on Doubtnut

doubtnut
पढ़ना हुआ आसान

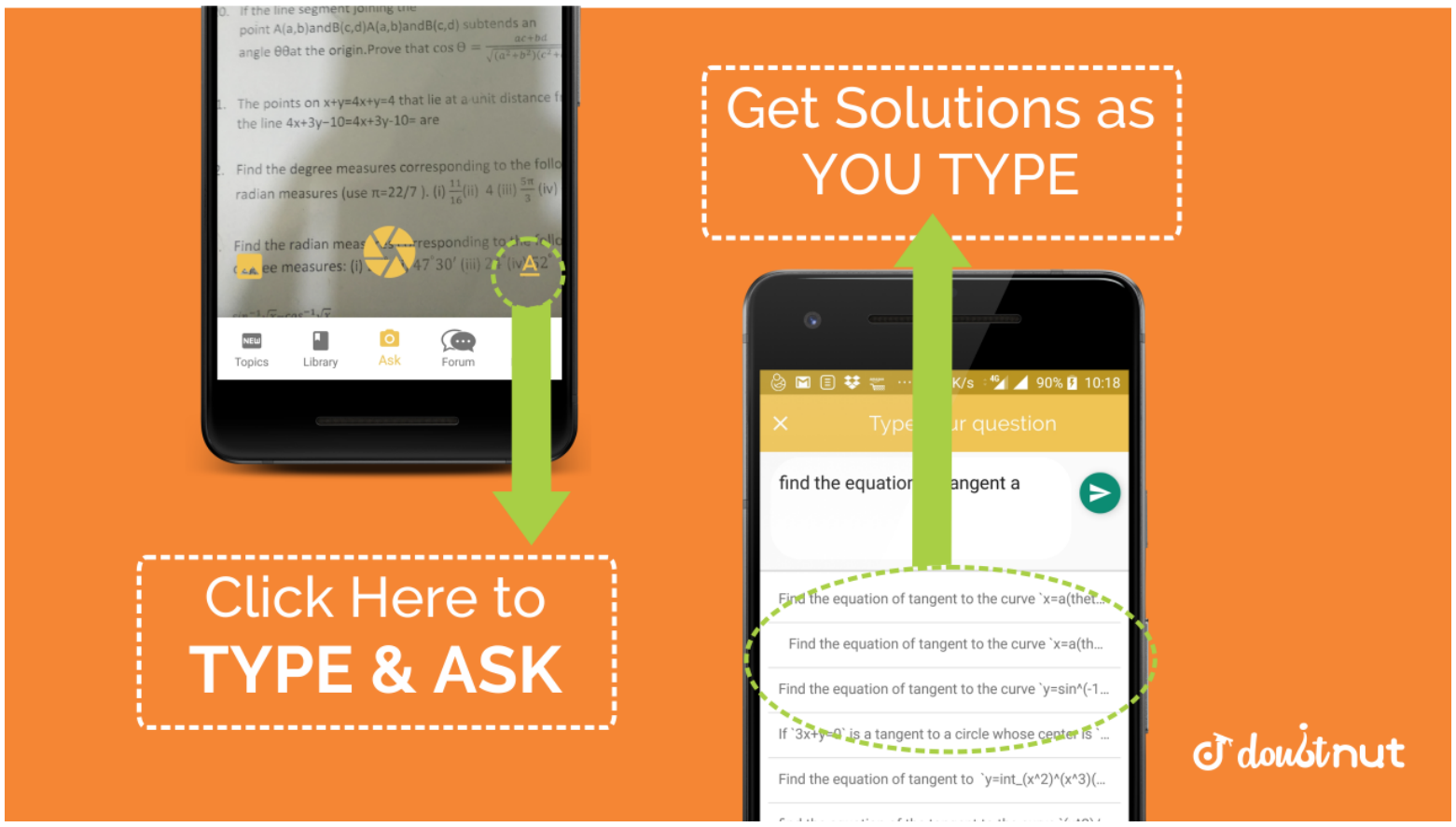

19A - 8417977

Prove that the relation R in the set A={1,2,3,4,5,6,7} given by

$R=\{(a,b):|a-b| iseven\}$ is an equivalence relation.

Watch Free Video Solution on Doubtnut

19B - 8418018

show that the function f in A = R - $\{\frac{2}{3}\}$ defined as f(x) =

$\frac{4x+3}{6x-4}$ is one one and onto. Hence find f^{-1}

Watch Free Video Solution on Doubtnut

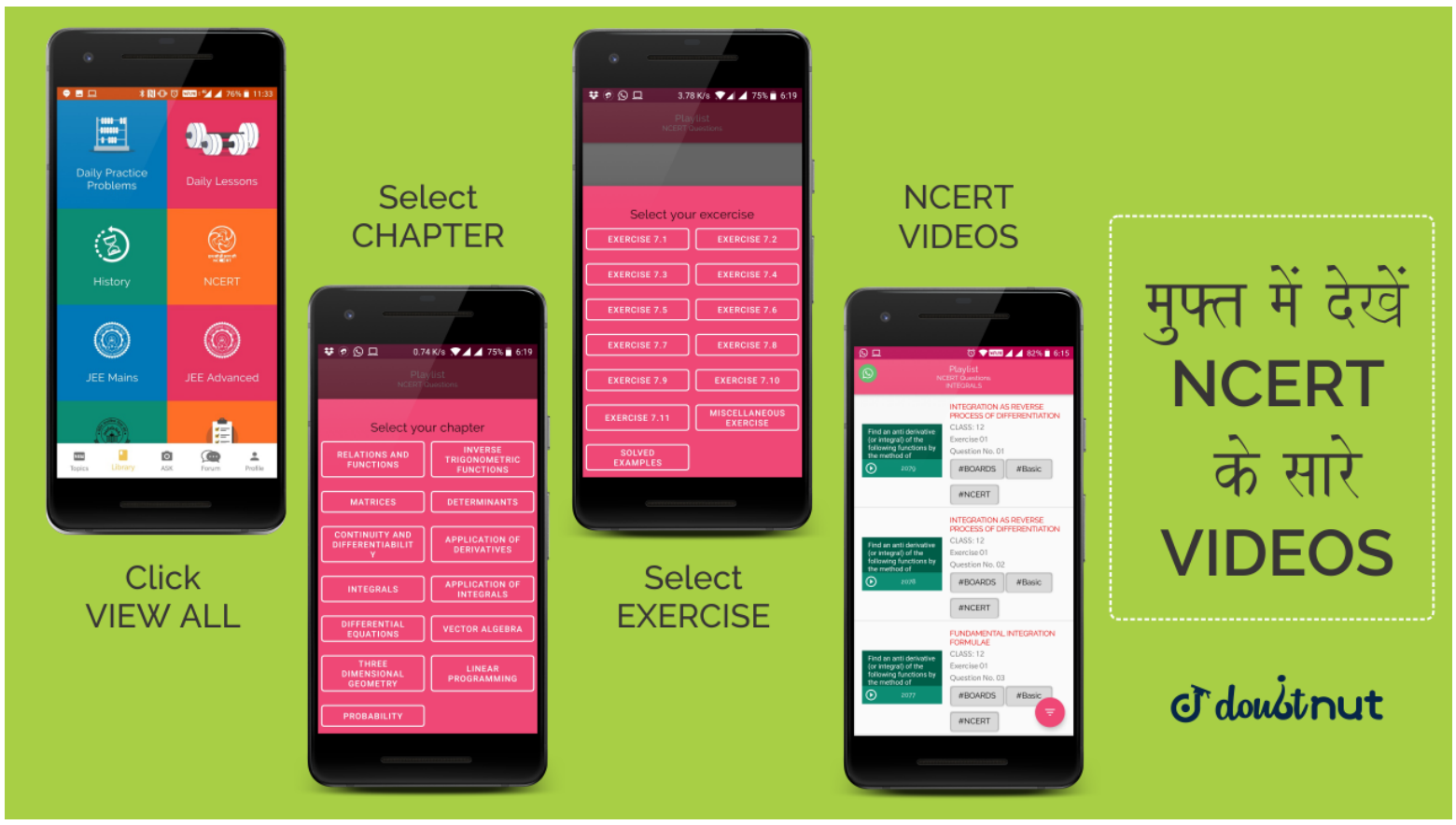

20A - 8417423	Find the particular solution of the differential equation: $\left(1+e^2x\right)dy+\left(1+y^2\right)e^x dx=0$, given that $y(0)=1$ Watch Free Video Solution on Doubtnut
20B - 8417378	Solve the following differential equation: $x\frac{dy}{dx}\sin\left(\frac{y}{x}\right)+x-y\sin\left(\frac{y}{x}\right)=0$ Watch Free Video Solution on Doubtnut
21 - 8417501	If $y=(\sin x)^x+\sin^{-1}\sqrt{1-x^2}$ then find $\frac{dy}{dx}$ Watch Free Video Solution on Doubtnut
22 - 8417531	$\int\cos 2x\cdot\cos 4x\cdot\cos 6x dx$ Watch Free Video Solution on Doubtnut
23 - 8417625	Find the interval in which the function f given by $f(x)=\sin 2x+\cos 2x, 0\leq x\leq\pi$ is strictly decreasing. Watch Free Video Solution on Doubtnut
24A - 8417668	

Obtain the inverse of the following matrix, using elementary operations: $A = \begin{bmatrix} 3 & 0 & -1 \\ 2 & 3 & 0 \\ 0 & 4 & 1 \end{bmatrix}$

Watch Free Video Solution on Doubtnut

24B - 8417776

Using matrices solve the following system of linear equations: $\begin{cases} 2x + 3y + 10z = 4 \\ 4x - 6y + 5z = 1 \\ 6x + 9y - 20z = 2 \end{cases}$.

Watch Free Video Solution on Doubtnut

25A - 8417888

Find the area of the region

$\{(x, y): y^2 \leq 6ax \text{ and } x^2 + y^2 \leq 16a^2\}$ using method

	of integration . Watch Free Video Solution on Doubtnut
25B - 8417950	Using integration, find the area of the triangle bounded by the lines: $4x - y + 5 = 0$, $x + y - 5 = 0$ and $x - 4y + 5 = 0$ Watch Free Video Solution on Doubtnut
26 - 8418040	A company manufactures two types of novelty souvenirs made of plywood. Souvenirs of type A require 5 minutes each for cutting and 10 minutes each for assembling. Souvenirs of type B require 8 minutes each for cutting and 8 minutes each for assembling. There are 3 hours 20 minutes available for cutting and 4 hours for assembling. The profit is Rs 5 each for type A and Rs 6 each for type B souvenirs.

	How many souvenirs of each type should the company manufacture m order to maximise the profit? Watch Free Video Solution on Doubtnut
27A - 8418224	Find the vector equation of the line passing through $(2, 1, -1)$ and parallel to the line $\vec{r} = \left(\hat{i} + \hat{j}\right) + \lambda\left(2\hat{i} - \hat{j} + \hat{k}\right)$. Also, find the distance between these two lines. Watch Free Video Solution on Doubtnut
27B - 8418147	Find the co-ordinates of the foot of perpendicular and its perpendicular distance drawn from the point $(1, 3, 4)$ to the plane $2x - y + 2 + 3 = 0$. Also find the image of the point $(1, 3, 4)$ in the plane. Watch Free Video Solution on Doubtnut
28 - 8418096	

A card from a pack of 52 cards is lost. From the remaining cards of the pack, two cards are drawn at random and are found to be both clubs. Find the probability of the lost card being of clubs.

Watch Free Video Solution on Doubtnut

29 - 8418286

Prove that the radius of the right circular cylinder of greatest curved surface area which can be inscribed in a given cone is half of that of the cone.

Watch Free Video Solution on Doubtnut

Download Doubtnut to Ask Any Math Question By just a click

Get A Video Solution For Free in Seconds

Doubtnut Has More Than 1 Lakh Video Solutions

Free Video Solutions of NCERT, RD Sharma, RS Aggarwal, Cengage (G.Tewani), Resonance DPP, Allen, Bansal, FIITJEE, Akash, Narayana, VidyaMandir

Download Doubtnut Today

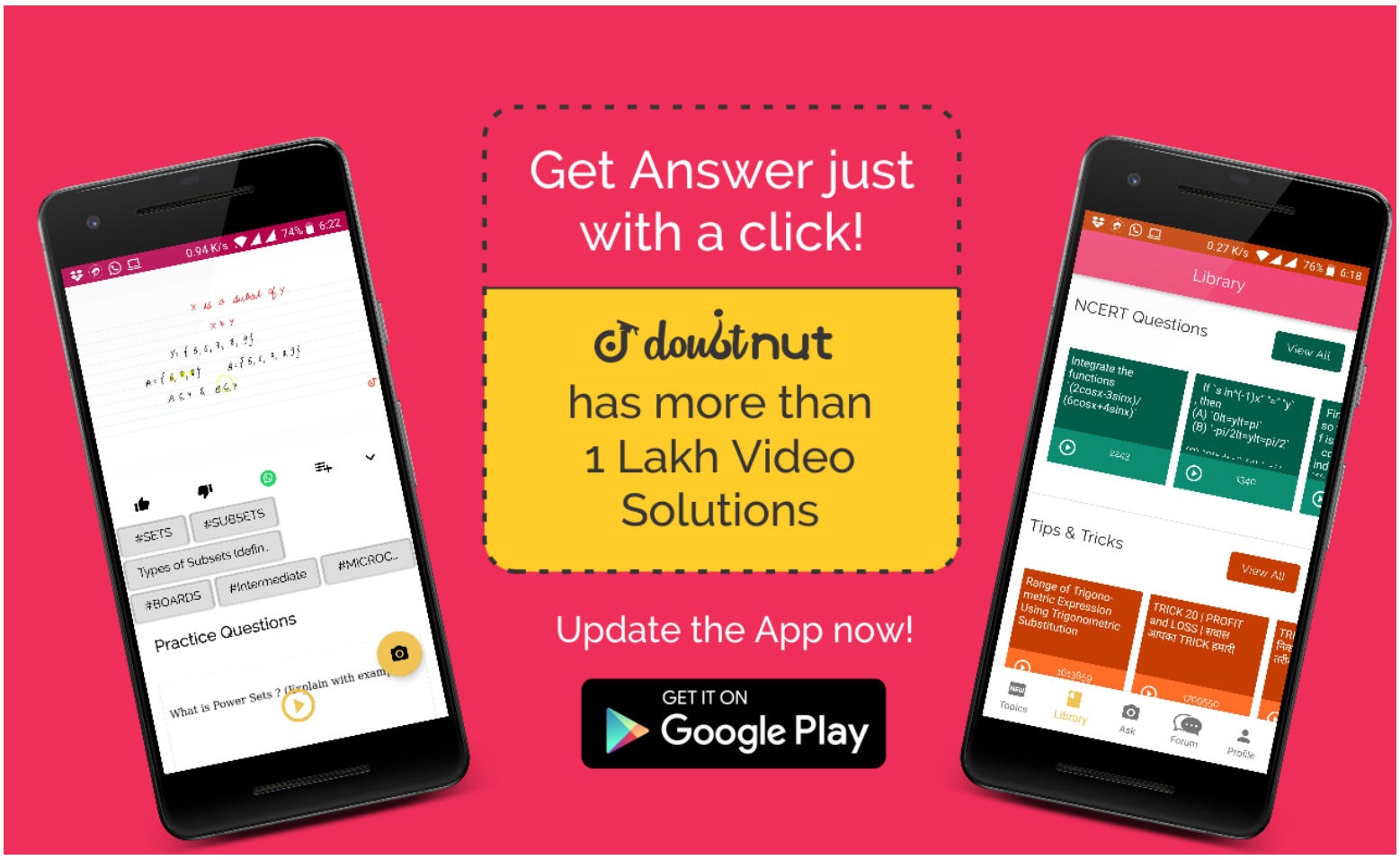

Download Doubtnut to Ask Any Math Question By just a click

Get A Video Solution For Free in Seconds

Doubtnut Has More Than 1 Lakh Video Solutions

Free Video Solutions of NCERT, RD Sharma, RS Aggarwal, Cengage (G.Tewani), Resonance DPP, Allen, Bansal, FIITJEE, Akash, Narayana, VidyaMandir

Download Doubtnut Today

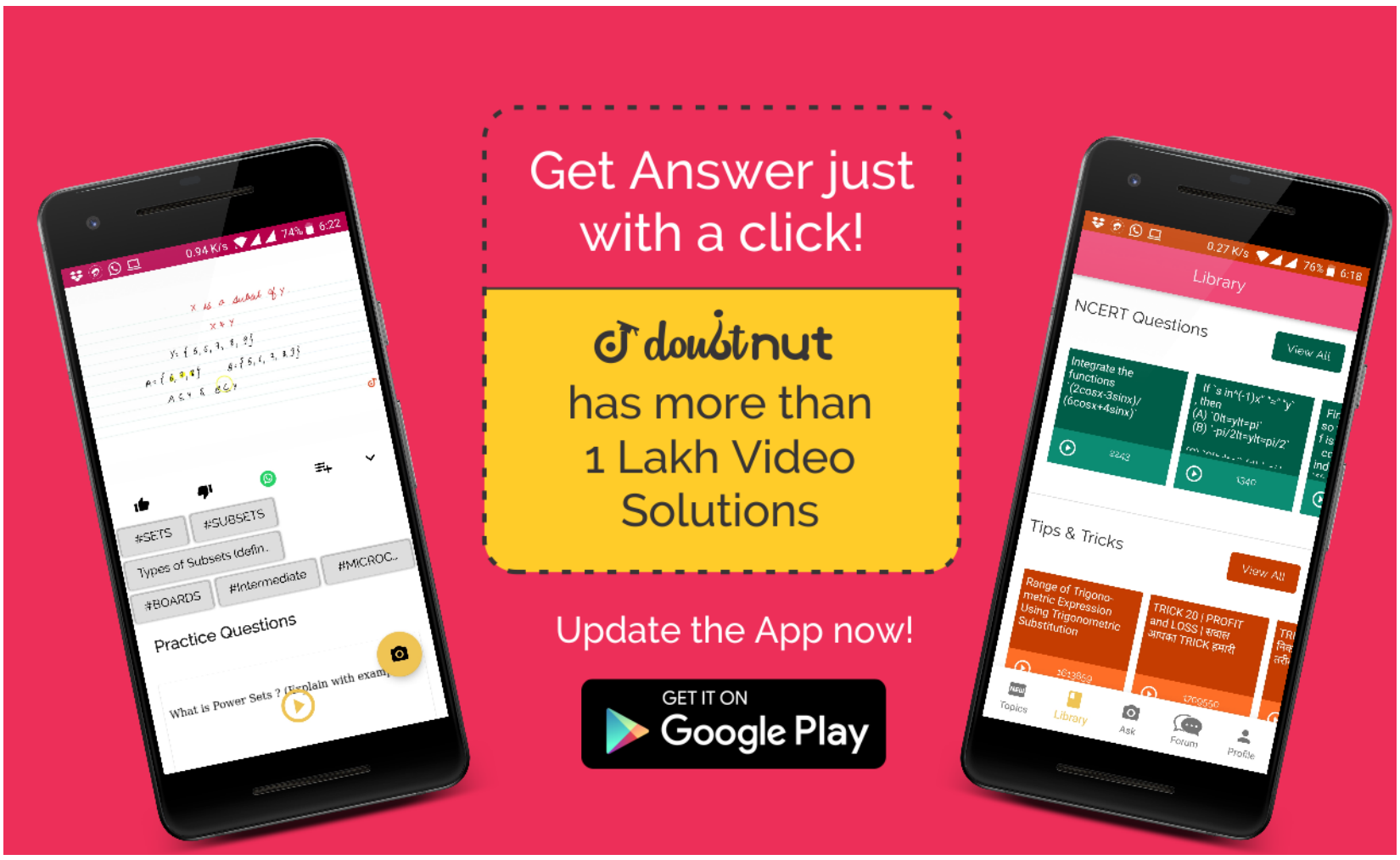